Extra Practice:

1.

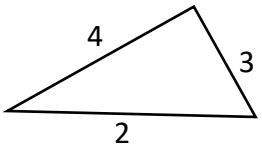

Determine if the following triangle is right triangle.

2.

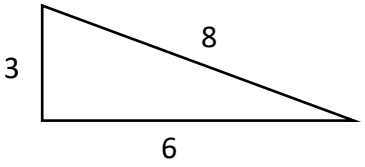

Determine if the following triangle is right triangle.

3.

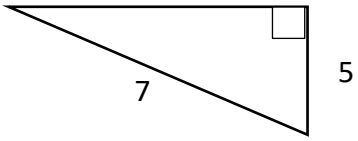

Find the missing side length and round to the nearest tenth.

4.

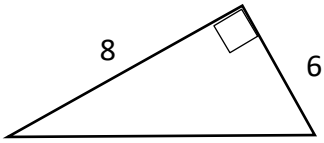

Find the missing side length and round to the nearest tenth.

5.

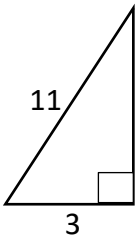

Find the missing side length and round to the nearest tenth.